JANUARY
Makugihon

FEBRUARY
Mahigugmaon

MARCH
Matinabangon

APRIL
Matinahuron

MAY
Mahapsay og Malimpyo

JUNE
Maabtik og Musunod sa Insaktong Oras

JULY
Maantigo og Maabilidad

AUGUST
Maginhunahunaon para sa Uban

SEPTEMBER
Madaginoton

OCTOBER
Matinud-anon

NOVEMBER
Masaligan

DECEMBER
Maalampuon

Republic of the Philippines
Department of Education
Regional Office IX, Zamboanga Peninsula

4

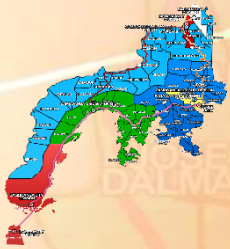

Zest for Progress
Zeal of Partnership

Mathematics
Quarter 3 – Module 5

How I Use My Time

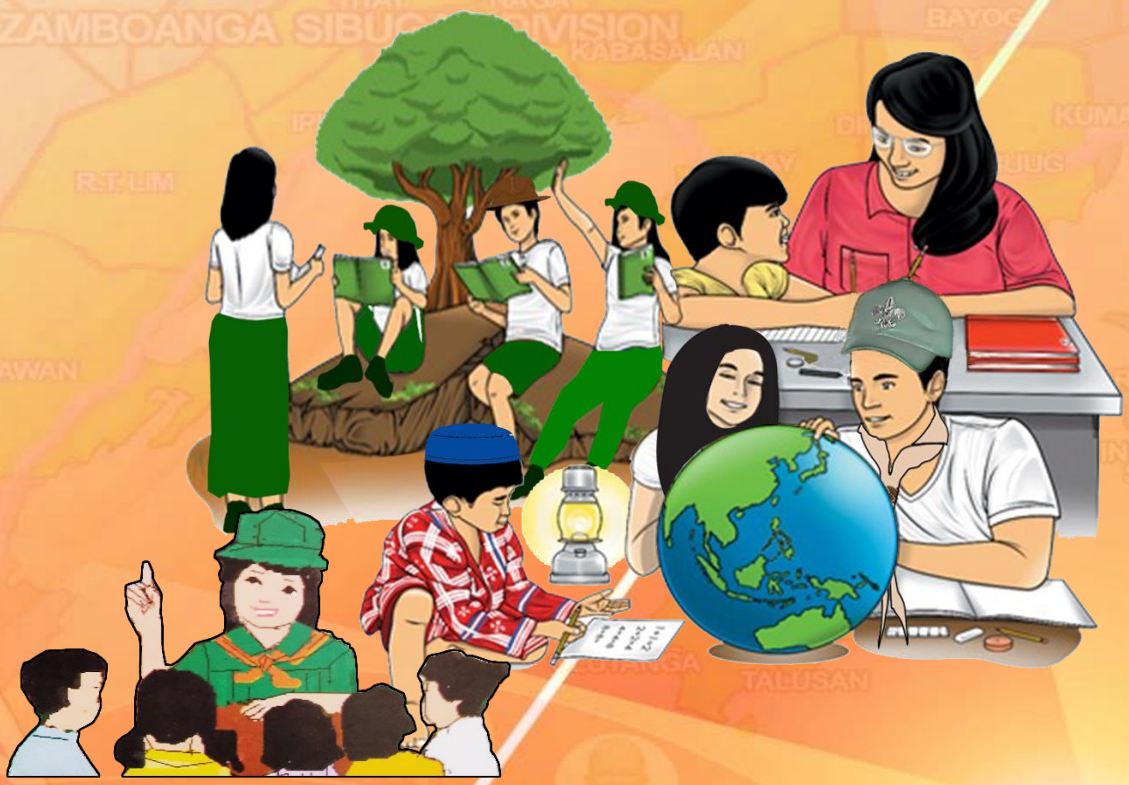

Name of Learner: _____

Grade & Section: _____

Name of School: _____

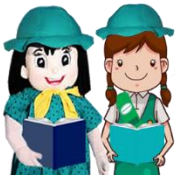

What I Need to Know

This module is divided into three lessons:

- Lesson 1: Finding elapsed time in minutes and seconds
- Lesson 2: Estimating the duration of time in minutes
- Lesson 3: Solving problem involving elapsed time

After using this module, you are expected to:

1. Find elapsed time in minutes and seconds **M4ME-IIIf-11**
2. Estimate the duration of time in minutes **M4ME-IIIf-12**
3. Solve the problem involving elapsed time **M4ME-IIIg-13**

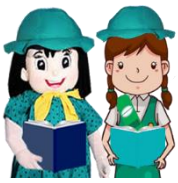

What I Know

Directions: Choose the letter of the best answer. Write the chosen letter on your paper.

1) What is elapsed time?
   A. The time when the activity starts
   B. The time when the activity ends
   C. The started time and the ended time
   D. The length of time spent for an activity

2) Which statement is TRUE about finding the elapsed time?
   A. Started time – Ended time = Elapsed time
   B. Ended time – Started time = Elapsed time
   C. Started time + Ended time = Elapsed time
   D. Ended time × Started time = Elapsed time

3) Jessil started eating her dinner at 6:35 P.M. and finished at 7:08 P.M. How long did she eat her dinner?
   A. 20 mins
   B. 25 mins
   C. 30 mins
   D. 33 mins

4) How long will Mrs. Don's travel if she departed at Ipil Bus Terminal @ 10:02 A.M. and arrived at Buug Bus Terminal at 11:00 A.M.?
   A. 45 mins
   B. 48 mins
   C. 55 mins
   D. 58 mins.
5) Last Saturday, Teacher Maribel had to do work at school. She started checking papers at 8:10 A. M. and then finished at 8:55 A. M. About how long did Teacher Maribel work?
   A. 20 minutes
   B. 30 minutes
   C. 40 minutes
   D. 50 minutes

6) Saturday was such a lazy day that Shann decided to stay in bed and watch cartoons. She started watching cartoons at 5:44 A.M. until 12:55 P.M. About how long did Shann watch Saturday cartoons?
   A. 6 hours
   B. 7 hours
   C. 8 hours
   D. 9 hours

7) What would be the estimated elapsed time if Mother Mely takes a walk from 6:03 A.M. to 6:54 A.M.?
   A. 30 minutes
   B. 40 minutes
   C. 50 minutes
   D. 60 minutes.

8) What are the steps in solving word the problem involving elapsed time?
   A. Plan, Understand, Solve, Check and Look Back
   B. Understand, Plan, Solve, Check and Look Back
   C. Solve, Understand, Plan, Check and Look Back
   D. Plan, Solve, Understand, Check and Look Back

9) Father Virgilio wakes up at 5:30 A.M. so that he will have time to feed chickens in his backyard. At 6:10 A.M., he is ready to go for church service. How long does it take him to feed the chickens? The problem asks you to find
   A. the started time he fed the chickens
   B. the finished time feeding the chickens
   C. the place to go after feeding the chickens
   D. the length of time spent in feeding the chickens

10. What is the answer to problem number 9?
   A. 30 minutes
   B. 35 minutes
   C. 40 minutes
   D. 45 minutes

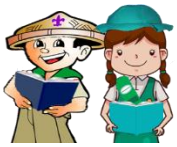

What's In

A. Write AM or PM when expressing the time for the following activities.

1. Eating breakfast _____
2. Having lunch _____
3. Attending the flag raising _____
4. 25 minutes before 6 in the morning _____
5. 9 minutes past 4 in the afternoon _____

B. Convert minutes to seconds and vice versa, hours to minutes, and vice versa.

1. 1 minute _____ seconds
2. 3 minutes _____ seconds
3. 60 seconds _____ minute
4. 1 hour _____ minutes
5. 60 minutes _____ hour

C. The words below are scrambled, arrange the letters to form the steps used in solving the problem.

_____ _____1. ELVOS
_____2. NALP
_____3. REDUNSDTAN
_____4. KCHEC dan KOOL KCAB
_____ 5. tawh si deksa?

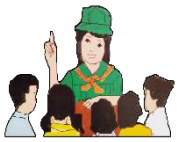

What's New

Read and discover:

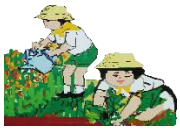

John Carlo is reading a book. He started at 4:10 P.M and finished at 4:55 P.M. How many minutes did he read?

Who is reading a book?_____
What time did he start reading?_____
What time did he finish reading?_____
What does the problem ask you to find?_____

What is it

- The problem asks you to **find the Elapsed time** of reading a book by John Carlo.
- An **elapsed time** is the length of time spent on an activity or event.
- There are two ways in solving the problem:

A. BY USING NUMBER LINE

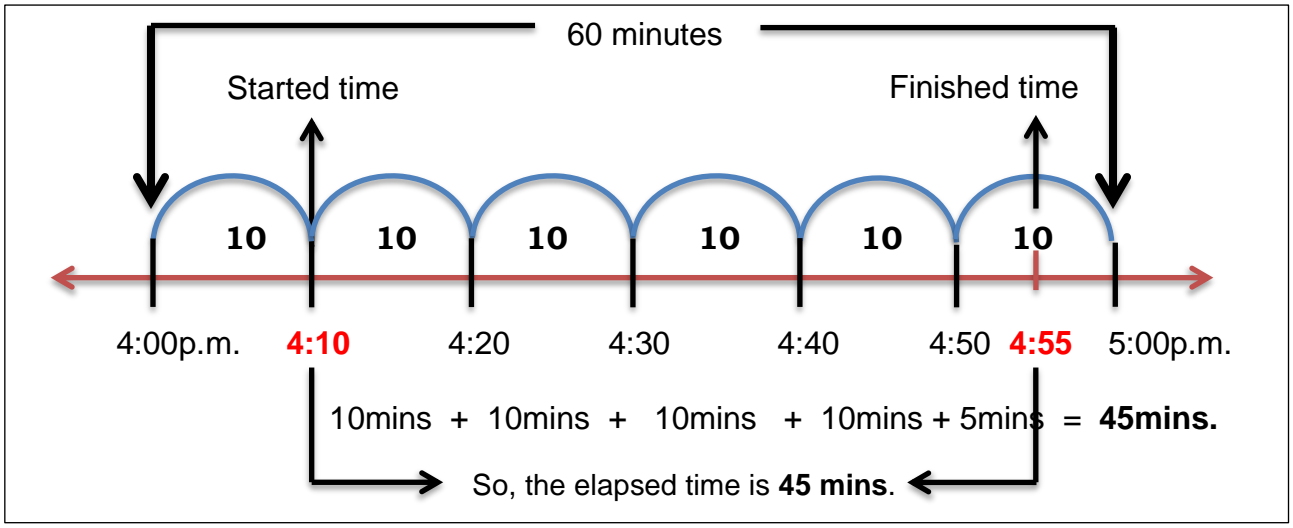

- Take a look at the number line, it represents 1 hour or 60 minutes where it is divided into six equal parts, each part is equivalent to **10 minutes** and if you are going to count all 10s in the number line that makes 60 minutes in all, half of the part is **5 minutes**.

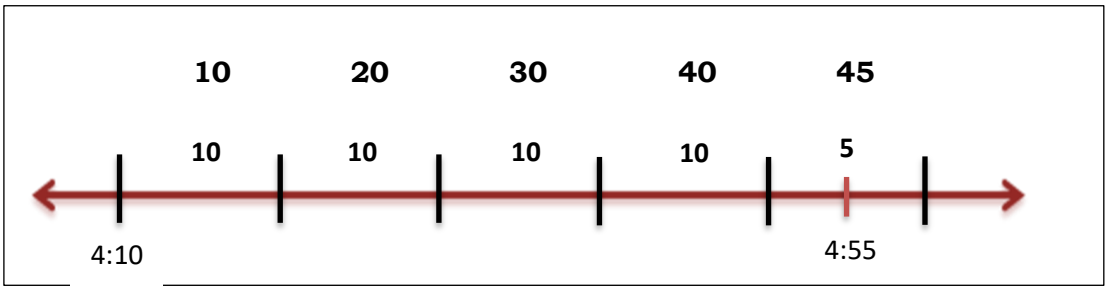

- If John Carlo is reading a book at **4:10 p.m.**, start counting the part from **4:10** to **4:55**, so

- The length of time that John Carlo spent reading a book is **45 mins**.

- Thus, you are going to add **10 + 10 + 10 + 10 + 5 = 45 minutes** is the **elapsed time.**

B. BY COMPUTATION

- Let's subtract the time he started reading from the time he finished reading.

Time finished – Time started = Elapsed Time
4:55 - 4:10 = _____

- Write this way. Align the numbers in the column of Minutes and Hours.

	Hours : Minutes
Time Ended	4 : 55
Time Started	− 4 : 10
	0 : 45

The elapsed time is **45 minutes.**

- Take a look at this example.

	H M	
	5 75	
Time ended	~~6:15~~ →	5:75
Time started	- 5:25 →	- 5:25
		0: 50

- You have noticed that the minutes in Time started is greater, you cannot subtract 25 from 15, so you need to borrow 1 hour and rename 1 hour as 60 minutes. Add 60mins and 15mins that makes 75mins. In other words, you regroup the time ended from 6:15 to 5:75. Then you can do the subtraction process. So, the elapsed time is **50 minutes.**

- Look at the table below.

Start Time	End Time	Elapsed Time
0 : 08 : 05	0 : 08 : 45	

	Hours : Minutes : Seconds
Time Ended	0 : 08 : 45
Time Started	- 0 : 08 : 05
	0 : 00 : 40

Elapsed time is **40 seconds.**

- To make computation easier, let us **ESTIMATE the actual time**. Round off the time in minutes to its nearest minute, then subtract the rounded times. Look at the table below

Actual time		Estimated time
3:57	**rounded to →**	**3:60**
-3:13	**rounded to →**	**-3:10**
0:44		**0:50**

- To **estimate** 3:57 and 3:13, we rounded them to the nearest minute. Round 3 hours and 57 minutes to 3 hours and 60 minutes. Round 3 hours and 13 minutes to 3 hours and 10 minutes. Now it is very easy for you to find the elapsed time because numbers now are ending zero.

- There are 50 minutes when you subtract 3:60 and 3:10. So, they went shopping for about **50 minutes**. This is the **estimated elapsed time**.

- Another example of estimated elapsed time, when you round off 4 hours and 35 minutes, it will become 5 hours. BUT if you round off 4 hours and 25 minutes, it remains 4 hours. Always remember that 1 hour is equivalent to 60 minutes, more than 30 minutes is counted as 1 hour.

4 hrs 35 mins → rounded to → 5 hrs

4 hrs 28 mins → rounded to → 4 hrs

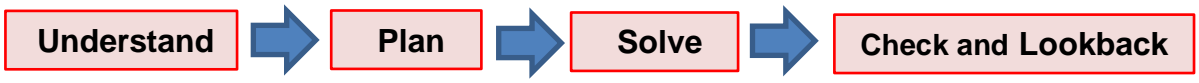

Khian, Josh, and Rika went to the park to play. They started playing at 3:13 P.M. They went home at around 3:57 P.M. About how many minutes did they play?

What are the kids love doing? _____
At what time did they start and end playing?_____
What is asked in the problem?_____
How will you solve the problem?_____

- To **solve a word problem involving elapsed time**, there are steps that you will follow:

Steps	Answer
Understand	
1. What is asked in the problem?	The amount of time the kids are playing.
2. What are the given facts?	3:13 P.M. (Time started) 3:57 P.M. (Time ended)
Plan	
3. What operation will you use?	Subtraction
4. What is the number sentence?	3:57 – 3:13 = N (Time ended – Time started=N)
Solve	
5. How is the solution done?	**3:57** **- 3:13** **0:44**
Check and Lookback	
6. What will you do to check your answer?	Add the difference to the subtrahend **3:13** **0:44** **3:57**
7. What is the answer to the problem?	Kids spent **44 minutes** playing in the park.

- Always remember in solving the problem to follow the steps.

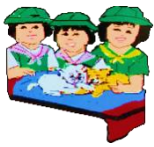

- Note down the time the activity/event started and the time it finished.

What's More

A. Match column A with the elapsed time in column B.

Column A

	Start Time	End Time
_____ 1.	0 : 03 : 04	0 : 03 : 56
_____ 2.	0 : 06 : 10	0 : 06 : 40
_____ 3.	10 : 01 a.m.	10 : 55 a.m.
_____ 4.	12 : 25 p.m.	12 : 51 p.m.
_____ 5.	3 : 25 a.m.	4 : 05 a.m.

Column B

Elapsed Time

A. 30 seconds
B. 54 minutes
C. 26 minutes
D. 52 seconds
E. 40 minutes

B. Find the estimated and elapsed times in each situation below.

1. The Diaz family arrived in Zamboanga City at 10:28 in the morning. They left their house at 10:00 A.M.
   Actual elapsed time _____ Estimated elapsed time _____

2. Section A of the Grade 4 Class of Buug Central SPED Center started their tour around the Poblacion at 8:06 A.M. they went back to school at 8:58 A.M.
   Actual elapsed time _____ Estimated elapsed time _____

3. Irish started eating her dinner at 6:35 P.M. and finished eating at 7:03 P.M.
   Actual elapsed time _____ Estimated elapsed time _____

4. Rex was called to the Principal's office at 3:22 P.M. he came back to his room at 3:45 P.M.
   Actual elapsed time _____ Estimated elapsed time _____

5. Jhuleanne and Ysabelle started working on their project in MAPEH at 5:30. They finished their project at 6:12 P.M.
   Actual elapsed time _____ Estimated elapsed time _____

C. Read the problem, then Match Column A with the answer in Column B.

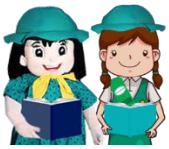

Mother prepared ingredients for baking some cake. She started to cook in the oven at 2:15 P.M. and was fully baked at 2:55 P.M. About how many minutes did mother bake the cake?

Column A	**Column B**
1. What is asked in the problem?	A. 40 minutes
2. What are the given facts?	B. 2:55 A.M. , 2:15 A.M.
3. What operation to be used?	C. Subtraction
4. What is the number sentence?	D. 2:55 - 2:15 = N
5. What is the answer to the problem?	E. The length of time it takes Mother to bake the cake

What I Have Learned

A. Fill in the blanks to complete the statement. Choose your answer in the box.

elapsed time	start	end
number line	computation	

An _____ is the length of time spent for an activity or event. There are two ways to find the elapsed time , using _____ and by _____. To compute the elapsed time, subtract _____ time from _____ time.

B. Estimate the elapsed time

6:48 → _____

− 6:16 → _____

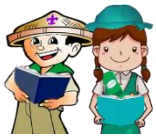

C. Fill in the blanks with the correct word that best complete the sentence.

- To solve a word problem involving elapsed time, we follow the steps in solving word problems:

  - Step 1 _____ the problem by asking these questions
    - What is asked?
    - What are given facts?
  - Step 2 _____ what to do
    - What operation to be used?
    - What is the number sentence?
  - Step 3 _____ the problem
    - How is the solution done?
  - Step 4 _____ your answer
    - What will you do to check if your answer is correct?
    - _____ Minuend and elapsed time
    - What is your answer

What I Can Do

A. Directions: Find the elapsed time shown in the table for each activity. Write the letter of the correct answer in your paper.

FRIENDLY AIRLINES SCHEDULES			
Departure/From (Start time)		**Arrival/To (End Time)**	
Manila	7:05 A.M.	Pagadian City	7:55 A.M.
Pagadian City	9:05 A.M.	Manila	9:55 A.M.
Cebu City	3:35 P.M.	Pagadian City	4:20 P.M.
Pagadian City	2:45 P.M.	Cebu City	3:30 P.M.
Manila	5:05 P.M.	Cagayan de Oro City	6:55 P.M.

1. How long is the flight from Manila to Pagadian City?
   A. 30 mins. C. 45 mins.
   B. 35 mins. D. 50 mins.

2. Mr. Lu will go home to Pagadian City from Cebu City, how long will his flight be?
   A. 25 mins. C. 45 mins.
   B. 35 mins. D. 55 mins.

3. How many minutes is the flight from Pagadian City to Cebu City?
   A.40 mins. C. 50 mins.
   B.45 mins. D. 55 mins.

4. How long will a group of tourists travel from Manila to Cagayan de Oro City?
   A. 1 hour and 40 mins. C. 1 hour and 50 mins.
   B. 1 hour and 45 mins. D. 1 hour and 55 mins.

5. How long will Sam's flight be if she goes back to Manila from Pagadian City?
   A. 40 mins. C. 50 mins.
   B. 45 mins. D. 55 mins

B. Directions: Estimate the time in minutes spent doing different activities.

Activity	Time started	Time ended	Estimated time duration
Taking a bath	5:15 A.M.	5:26 A.M.	
Cooking breakfast	5:30 A.M.	6:13 A.M.	
Washing dishes	6:45 A.M.	7: 00 A.M.	
Riding a tricycle	7:25 A.M.	7:57 A.M.	
Cleaning the classroom	8:05 A.M.	8:46 A.M.	

C. Directions: Read and solve the word problem involving elapsed time. Write your answer in your paper.

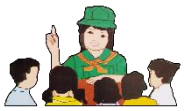

Yumi is answering her Summative Test for 40 minutes. If she started at 9:20 A.M., at what time will she finish the test?

1. What is asked? _____
2. What are given? _____
3. What operation will you use? _____
4. What is the number sentence? _____
5. What is the answer? _____

Assessment

Directions: Choose the letter of the best answer. Write the chosen letter in your paper.

1. What is the length of time spent for an activity called?

   A. Ended time
   B. Started time
   C. Elapsed time
   D. Estimated time

2. Which statement is TRUE about finding elapsed time?

   A. Started time – Ended time = Elapsed time
   B. Ended time – Started time = Elapsed time
   C. Started time + Ended time = Elapsed time
   D. Ended time × Started time = Elapsed time

3. Write down the time shown by the two clocks, then find the elapsed time.

Start time	End Time	Elapsed Time
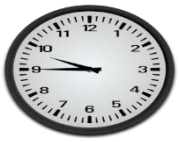	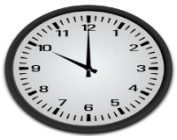	
_____	_____	_____

   A. 15 mins
   B. 20 mins
   C. 25 mins
   D. 30 mins

4.

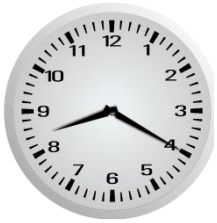

Use the clock to answer the question. The clock tells the time now. Sam takes a nap for 25 minutes from now, at what time will she wake up?

A. 7:25
B. 8:25
C. 8:45
D. 9:45

5. Last Saturday, Teacher Maribel had to do work at school. She started checking papers at 8:10 A. M. and then finished at 8:55 A. M. About how long did Teacher Maribel work?

A. 20 minutes
B. 30 minutes
C. 40 minutes
D. 50 minutes

6. Saturday was such a lazy day that Shann decided to stay in bed and watch cartoons. She started watching cartoons at 5:44 A.M. until 2:55 P.M. About how long did Shann watch Saturday cartoons?

A. 7 hours
B. 8 hours
C. 9 hours
D. 10 hours

7. After assignments, Yumi's mother gave her a break to ride her new bicycle. She started riding at 3:01 P.M. and finished at 3:56 P.M. how long did she ride her bicycle?

A. 40 minutes
B. 45 minutes
C. 50 minutes
D. 55 minutes

8. What are the steps in solving word problem involving elapsed time?

A. Plan, Understand, Solve, Check and Look Back
B. Understand, Plan, Solve, Check and Look Back
C. Solve, Understand, Plan, Check and Look Back
D. Plan, Solve, Understand, Check and Look Back

9. Father Virgilio wakes up at 5:30 A.M. so that he will have time to feed chickens in his backyard. At 6:10 A.M., he is ready to go for church service. How long does it take him to feed the chickens? The problem asks you to find

A. the started time he fed the chickens
B. the finished time feeding the chickens
C. the place to go after feeding the chickens
D. the length of time spent in feeding the chickens

10. What is the answer to problem number 9?

A. 30 minutes
B. 35 minutes
C. 40 minutes
D. 45 minutes

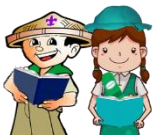

Additional Activities

A. Write down the time shown by the clocks, then find the elapsed time.

	Start time	End time	Elapsed time
1.	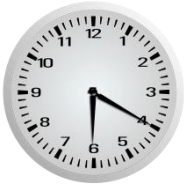 _____	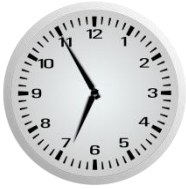 _____	_____
2.	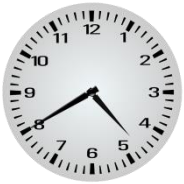 _____	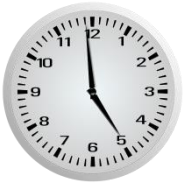 _____	_____
3.	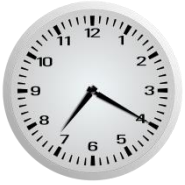 _____	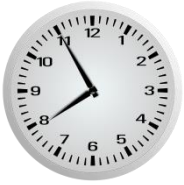 _____	_____

B. Draw lines to connect times that have an estimated time of 40 minutes. One is done for you.

5:05 P.M	6:40 P.M.	7:58 P.M	
6:05 P.M.	12:24 P.M.	3:46 P.M	7:22 P.M.
4:30 P.M.	12:59 P.M.	3:05 P.M.	

C. Match Column A with Column B.

The Grade 4 pupils of Mrs. Emylene took their lunch after their classes at 11:45 A.M. If they finished eating at 12:30 P.M. , how long did they take their lunch?

Column A	**Column B**
1. What is asked?	A. 11:45 A.M. ,12:30 P.M.
2. What are the given facts?	B. Subtraction
3. What operation is needed?	C. 12:30 – 11:30 = N
4. What is the number sentence?	D. 55 minutes
5. What is the answer?	E. the length of time spent in eating their lunch

References

Chingcuangco, Ofelia G., M.A. Ed *Soaring High with Mathematics 4*.edited by Fedirico C. Castillo,Ed.dQuezon City: Saint Matthews Publishing, 2019.

Chingcuangco, Ofelia G., M.A. Ed *Soaring High with Mathematics 4 Teachers Manual.*edited by Fedirico C. Castillo,Ed.dQuezon City: Saint Matthews Publishing, 2019.

Tabilang, Alma R.,Ian Jay B. Arce, Rodrigo V. Pascua, Nelma P. Calayag, et al., *Mathematics 4 Learner's Material.* edited by Mary Jeanne B. Aldeguer. Pasig:Departmentof Education, 2015

Tabilang, Alma R.,Ian Jay B. Arce, Rodrigo V. Pascua, Nelma P. Calayag, et al., *Mathematics 4 Teachers Guide.* edited by Mary Jeanne B. Aldeguer. Pasig:Departmentof Education, 2015

Development Team

Writer: **Gemma P. Ito**
Buug Central SPED Center

Editor: **Cirilo M. Cuanan Jr.**
Joel Mar Q. Labe
Vilma S. Gumandao

Reviewer: **Gina I. Lihao**
EPS-Mathematics

Illustrator:

Layout Artist:

Management Team:

Evelyn F. Importante
OIC-CID Chief EPS

Dr. Jerry C. Bokingkito
OIC-Assistant SDS

Dr. Aurelio A. Santisas, CESE
OIC-Assistant SDS

Jeanelyn A. Aleman, CESO VI
OIC-Schools Division Superintendent